Who Has the Most Money?

Amazing Fact

The 1p, 2p, 5p, 10p, 20p and 50p coins can be put together to make a picture of the Royal Shield.

Challenge

Add the money in each purse together.

a.

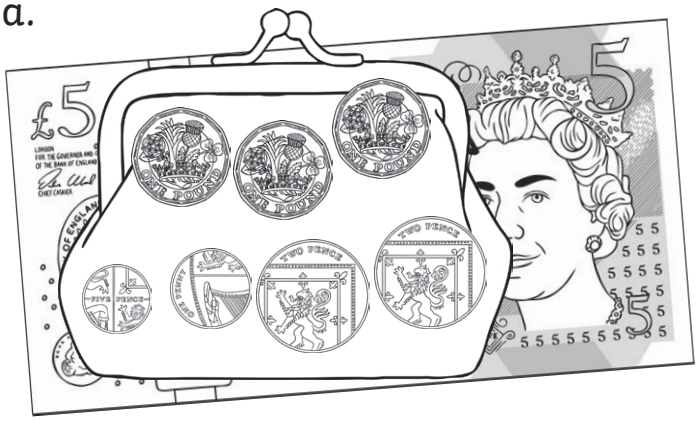

_____

b.

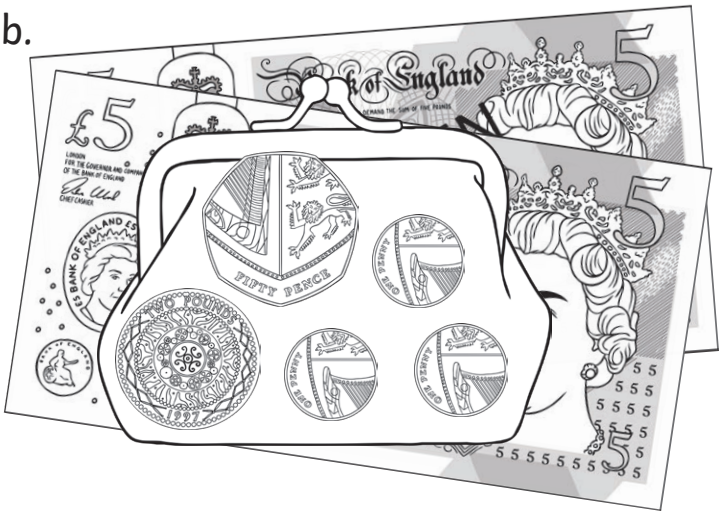

_____

c.

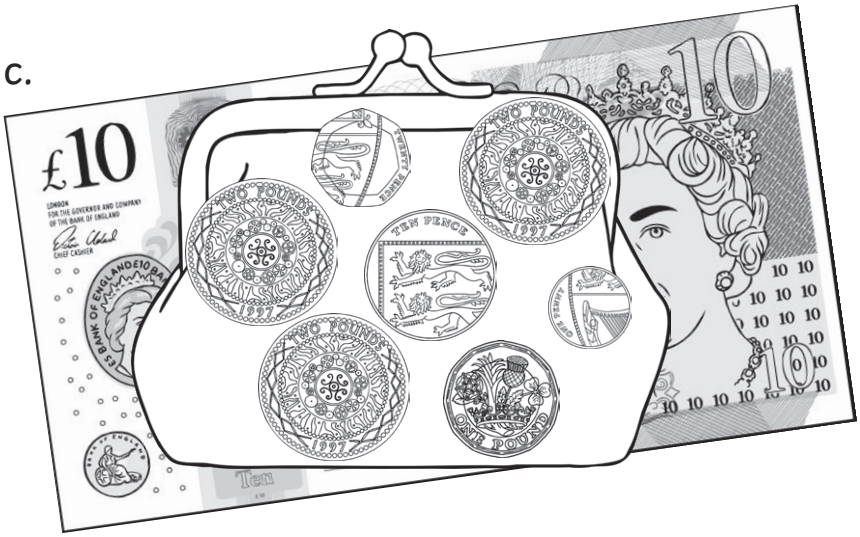

_____

d.

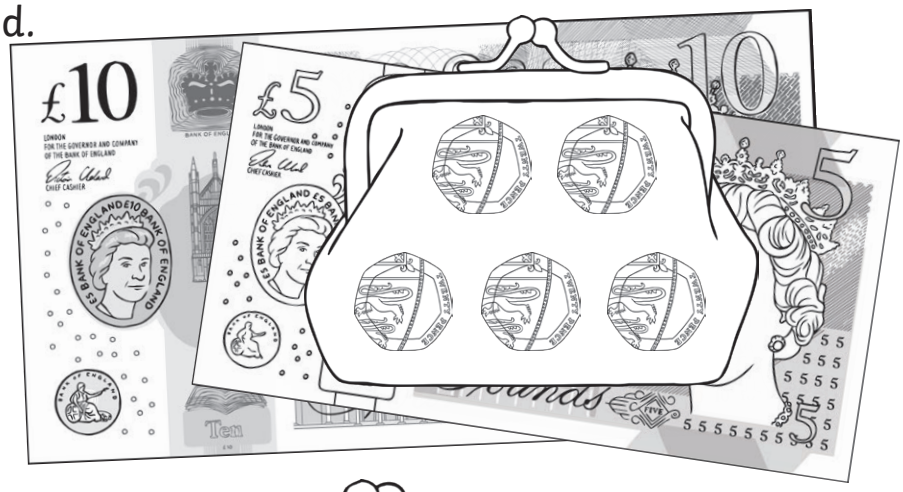

e.

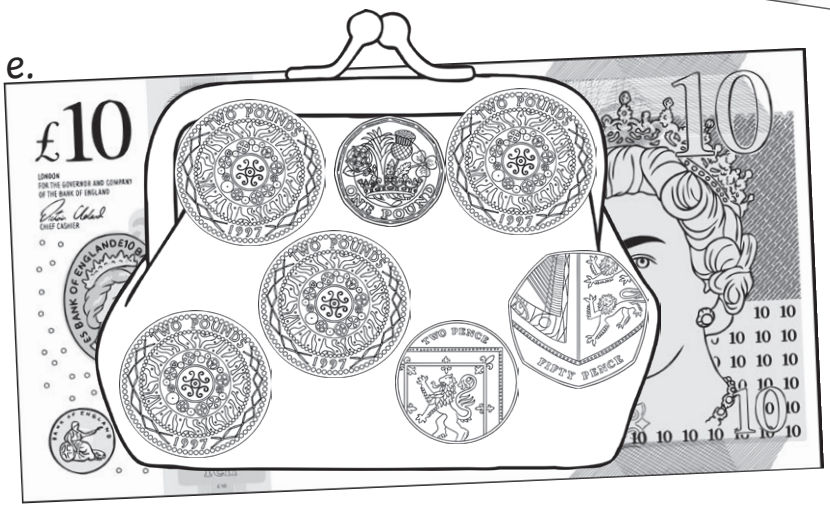

f.

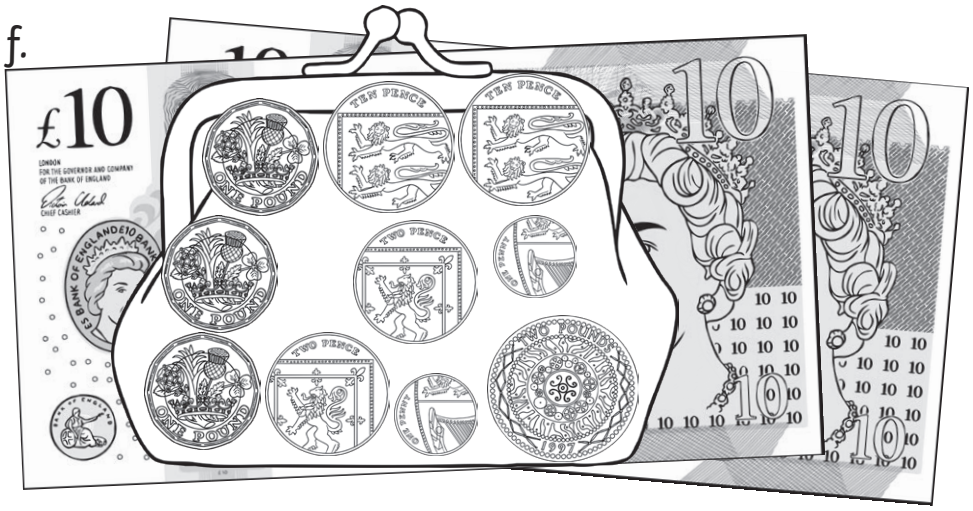

Now, order the purses from the the smallest to the greatest in the boxes.

☐ ☐ ☐ ☐ ☐ ☐

You could also try to find out:

- who the richest person in the world is;
- which country has the most billionaires;
- which are the poorest countries.

Who Has the Most Money? **Answers**

a.

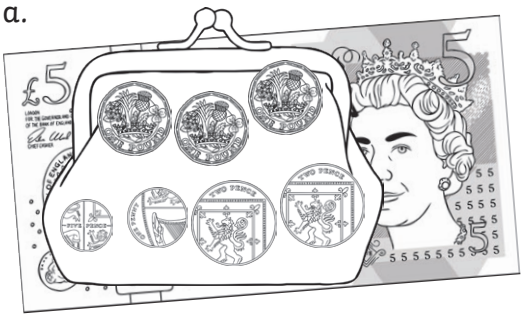

£8.10

b.

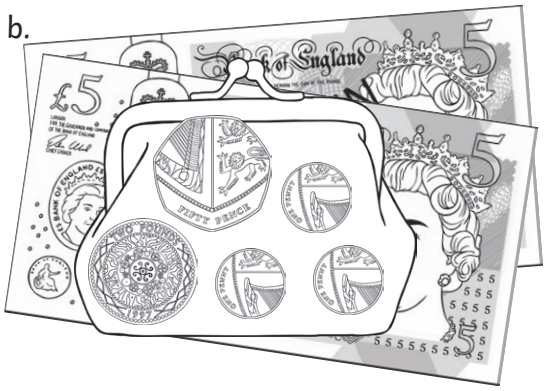

£12.53

c.

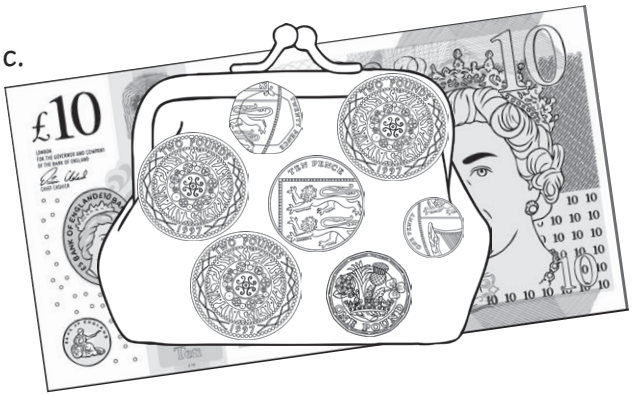

£17.31

d.

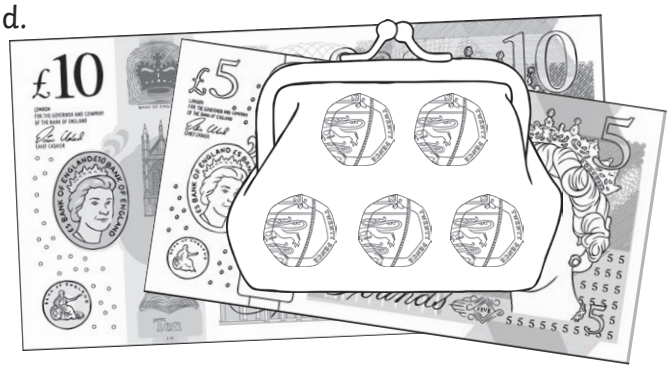

£16.00

e.

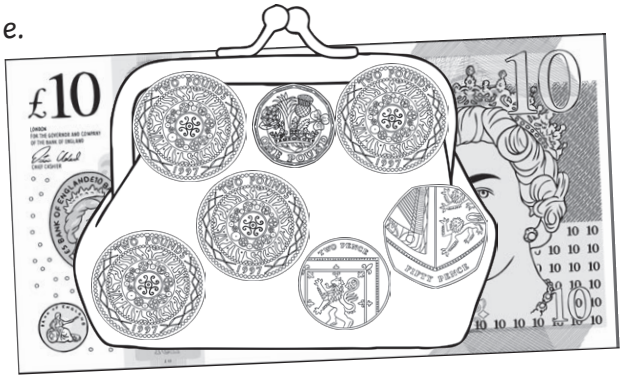

£19.52

f.

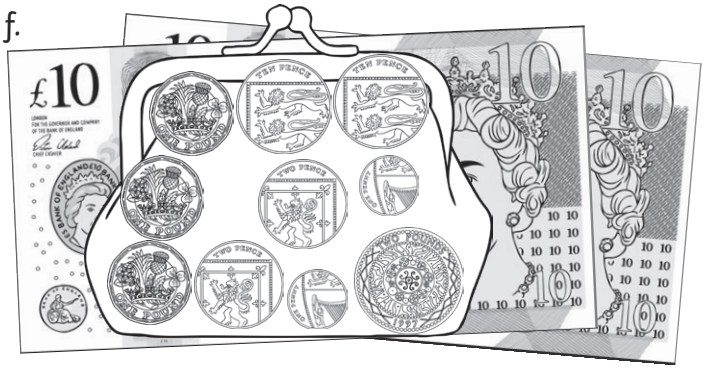

£25.26

Now, order the purses from the the smallest to the greatest in the boxes.

a	b	d	c	f	e